123

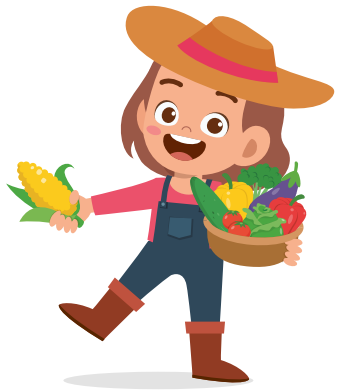

Cherche les chiffres qui manquent pour compléter les séries.

1 2 ... 4 ... 6 7 ... 9 ...

2 ... ... 5 6 ... 8

... ... 3 4 ...

1 ... 3 ... 5 ... ... 8 ... 10

... 3 4 ... ... 7 ... 9

1+2=

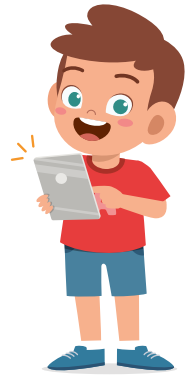

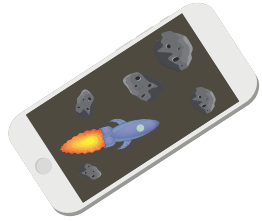

Résous toutes les additions.
Tu en es capable !

2 + 5 = ...
3 + 2 = ...
7 + 1 = ...
0 + 8 = ...
3 + 4 = ...

5 + 4 = ...
7 + 2 = ...
2 + 4 = ...
6 + 3 = ...
1 + 6 = ...

3 + 7 = ...
6 + 2 = ...
5 + 2 = ...
2 + 1 = ...
3 + 5 = ...

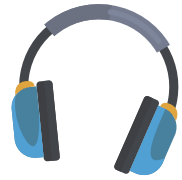

6 + 0 = ...
2 + 8 = ...
4 + 1 = ...
5 + 5 = ...
1 + 8 = ...

2 + 7 = ...
2 + 2 = ...
1 + 5 = ...
1 + 9 = ...
4 + 3 = ...

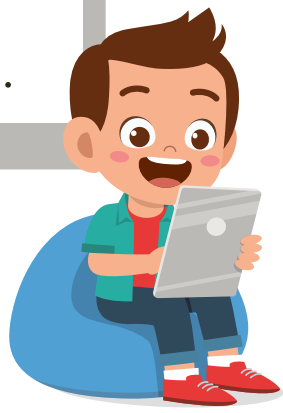

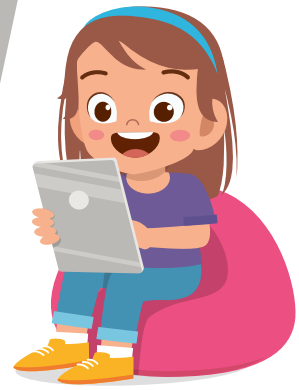

2+3=

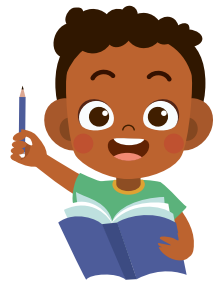

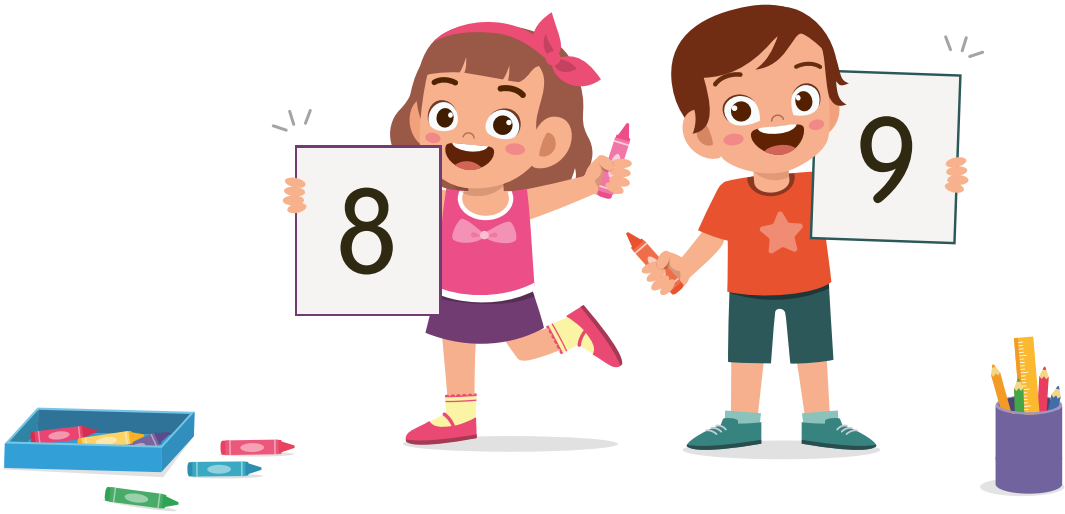

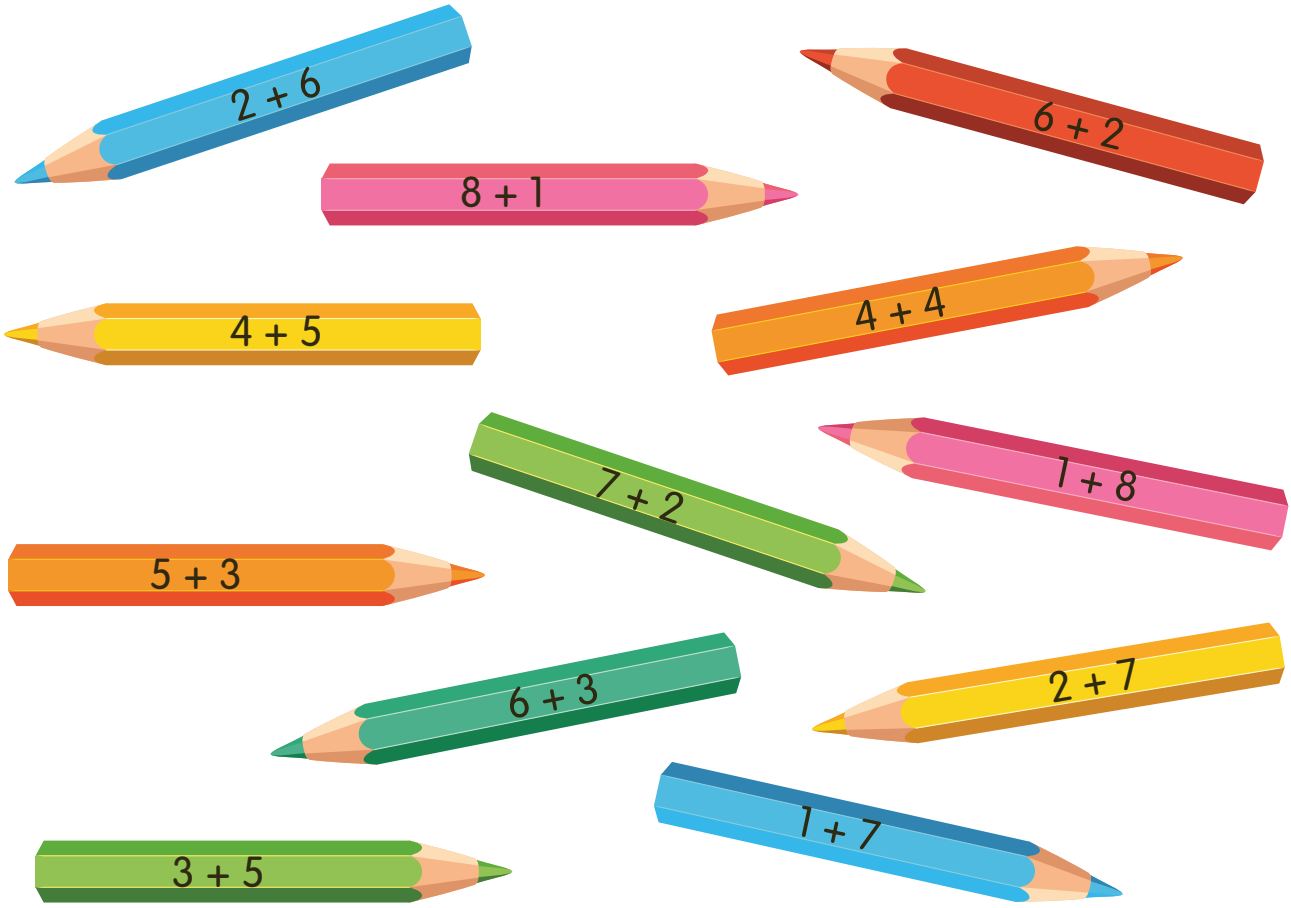

Regarde les additions et calcule ! Relie chaque crayon au bon enfant.

1+3=

Aide les grenouilles à faire des bonds en écrivant les bons nombres sur les pointillés.

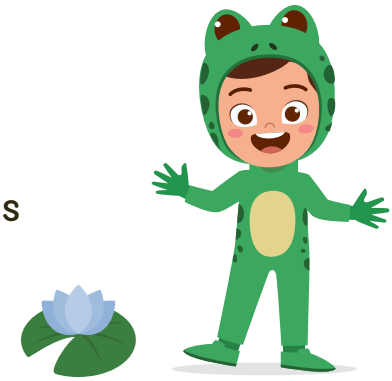

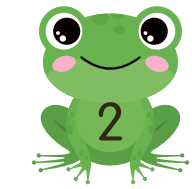

+ 1 → ... + 2 → ... + 1 → ...

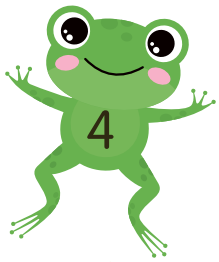

+ 2 → ... + 2 → ... + 2 → ...

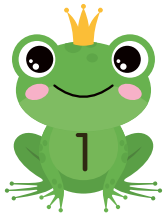

+ 3 → ... + 2 → ... + 1 → ...

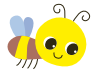

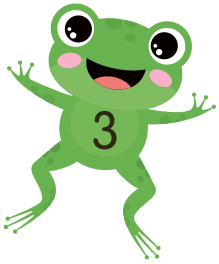

+ 4 → ... + 2 → ... + 1 → ...

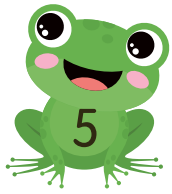

+ 2 → ... + 1 → ... + 2 → ...

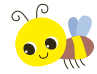

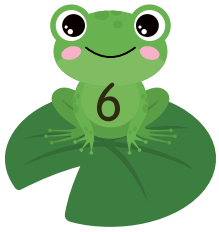

+ 1 → ... + 1 → ... + 1 → ...

2–1=

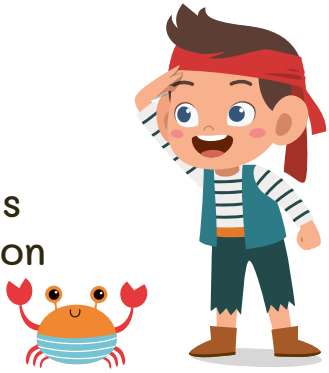

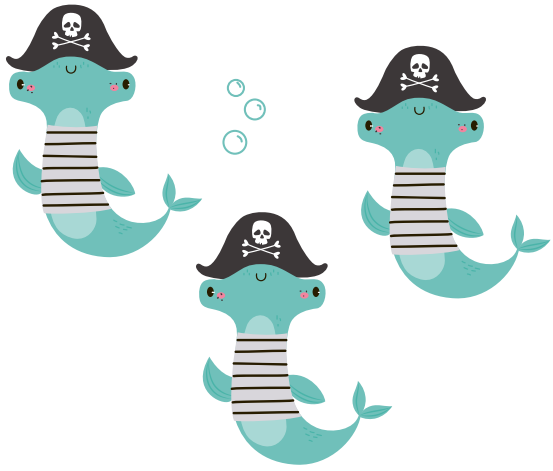

Compte les figures qui se trouvent dans chaque case. Entoure ensuite l'opération qui donne le même résultat.

6 –

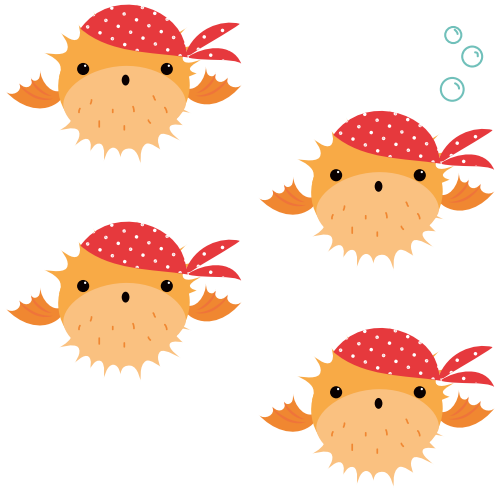

2 7 – 5 5 – 2

8 –

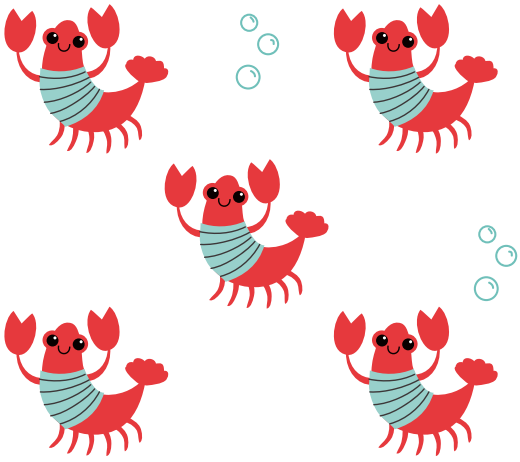

2 5 – 2 7 – 3

9 –

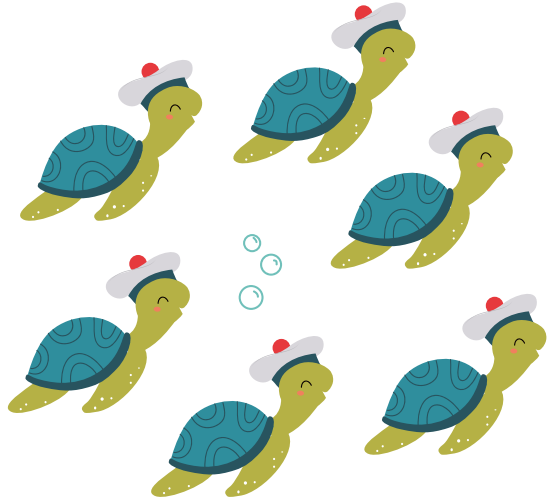

3 10 – 5 8 – 2

4 – 3 6 – 1 9 – 3

+ et –

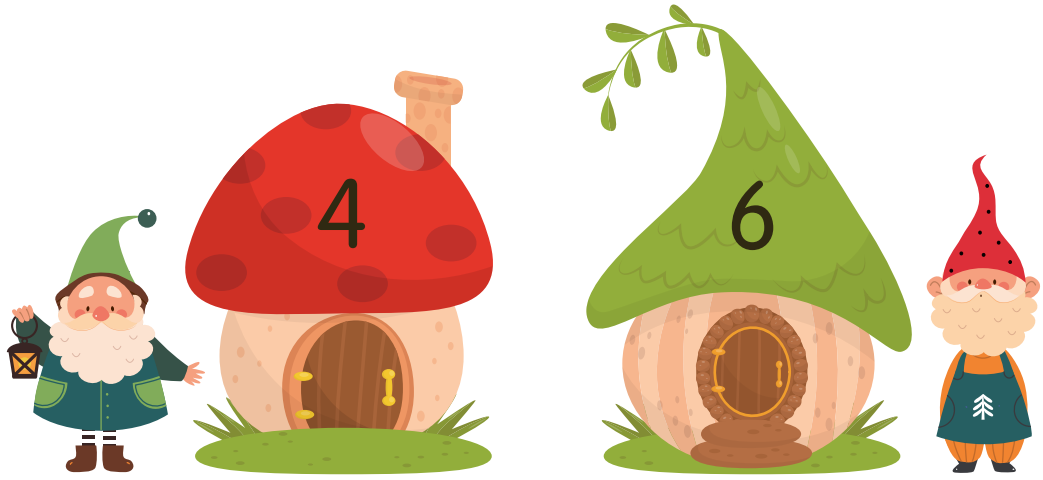

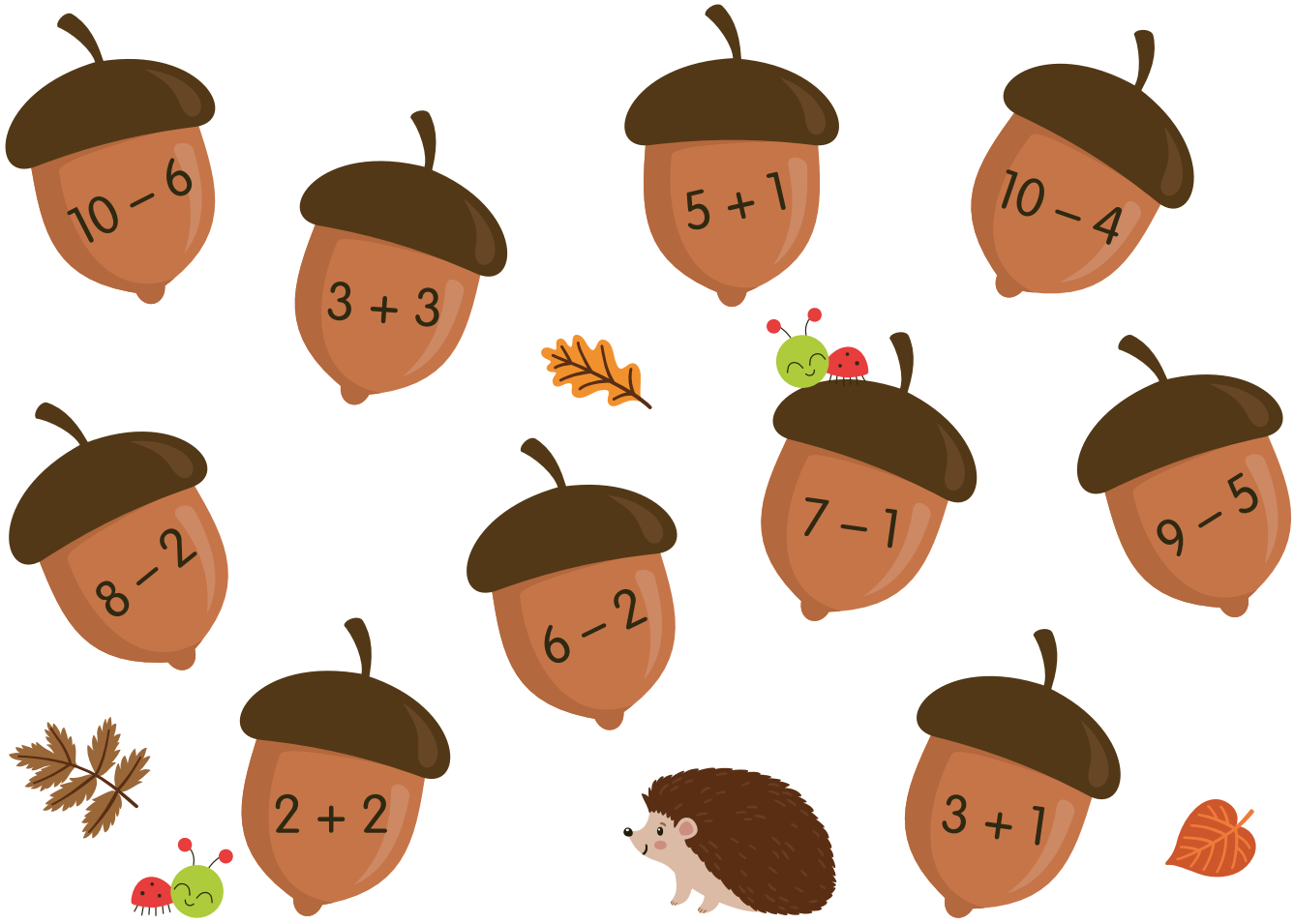

Quels glands va ramasser chaque lutin ?
Résous les opérations et relie chaque gland au bon lutin.